TEATE :

verificar exposição do tempo

~~Ir cortar~~

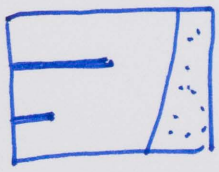

qual a distância? . fam NA PARALELA
ⓟ a luz alcança? .

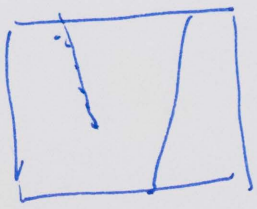

NA DIAGONAL

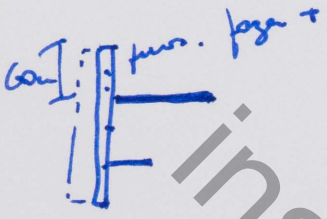

Experiência

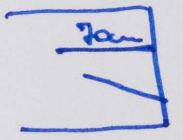

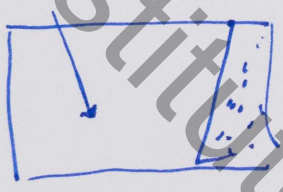

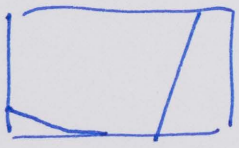

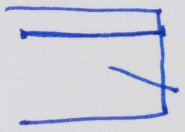

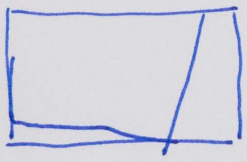

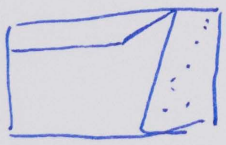

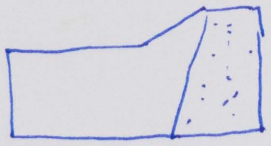

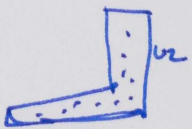

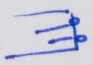

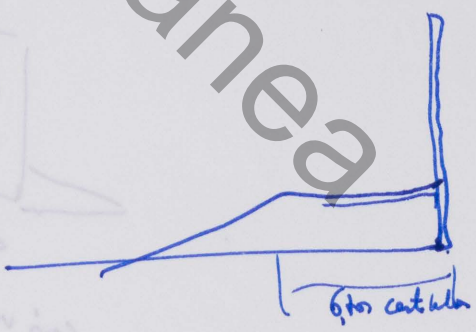

corte no chão: 2 2.feira
3 f.
4. f.

3 n leg.

tiver o trilho.

instituto de arte contemporânea

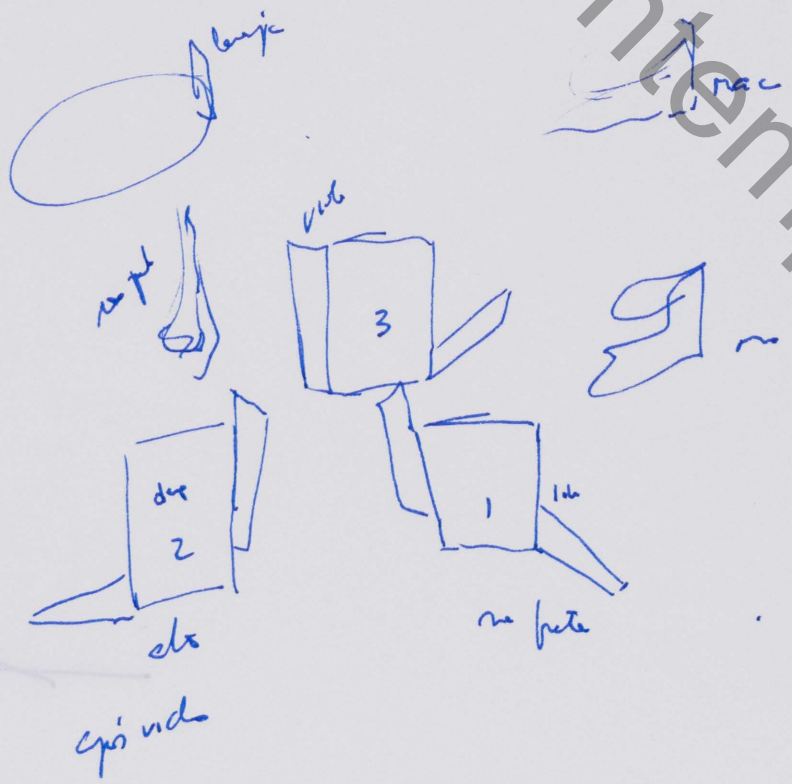

instituto de arte contemporânea